0 – 100 000 Number Line

Mark the following numbers on each number line below.

1.

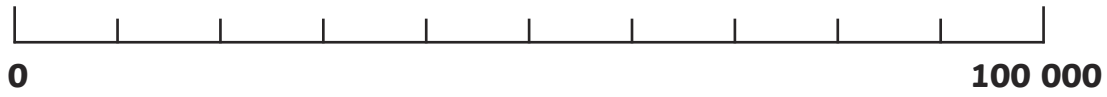

80 000
   20 000
   40 000

2.

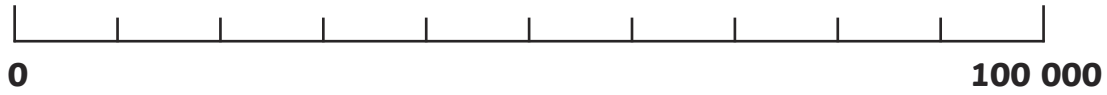

50 000
   75 000
   25 000

3.

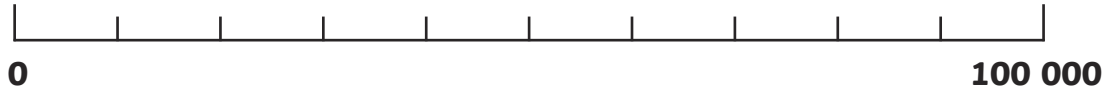

90 000
   30 000
   70 000

4.

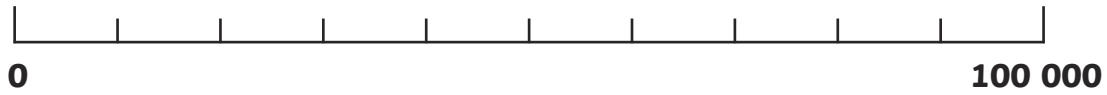

40 000
   70 000
   50 000

5.

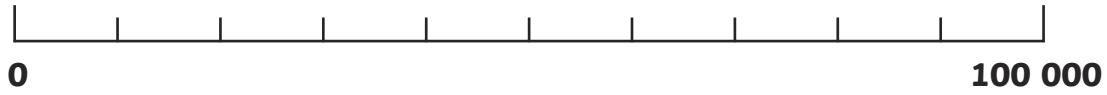

25 000
   85 000
   5000

6.

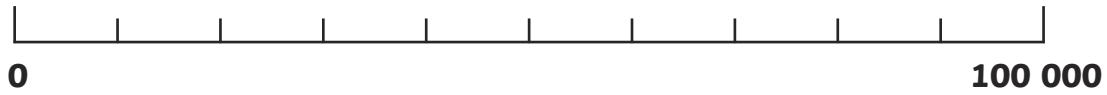

25 000
   90 000
   30 000

7.

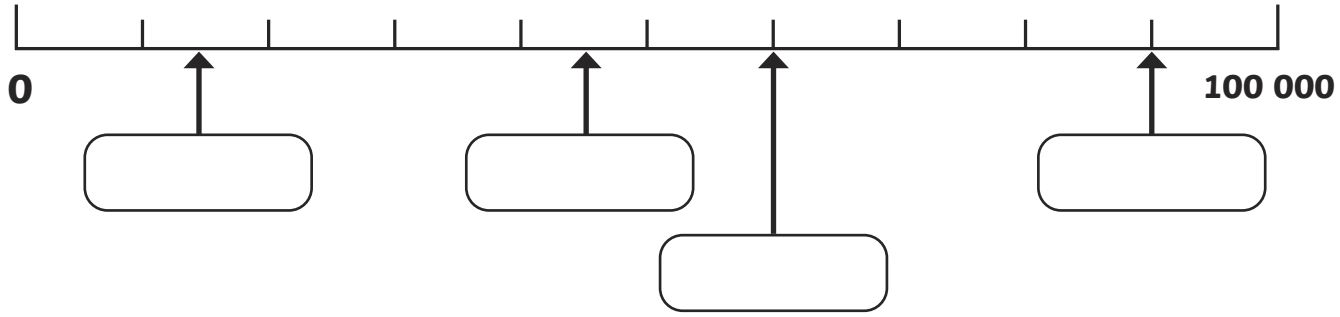

Estimate the value of the points marked on the number line below:

0 – 100 000 Number Line

Mark the following numbers on each number line below.

1.

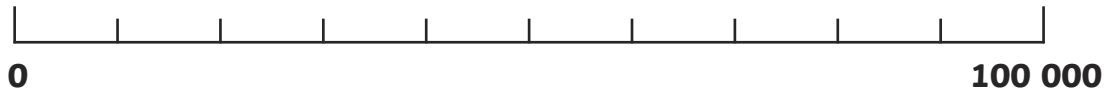

75 000
   35 000
   15 000

2.

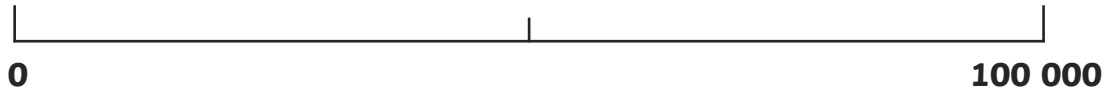

20 000
   60 000
   75 000

3.

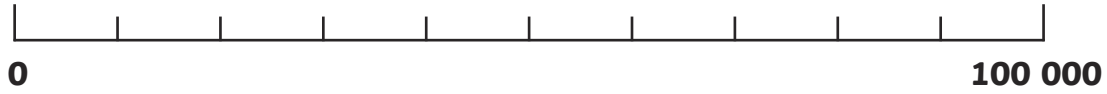

5000
   67 500
   25 000

4.

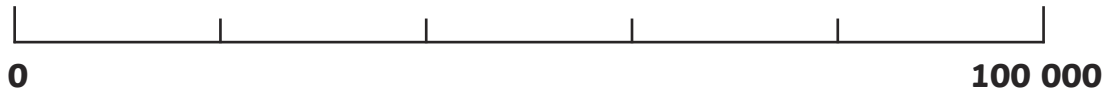

35 000
   95 000
   60 000

5.

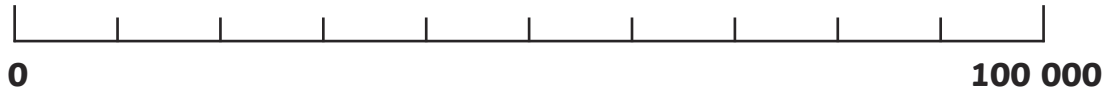

70 000
   35 000
   95 000

6.

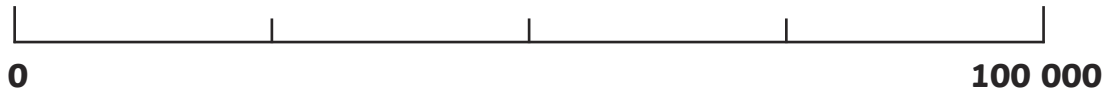

40 000
   85 000
   65 000

7.

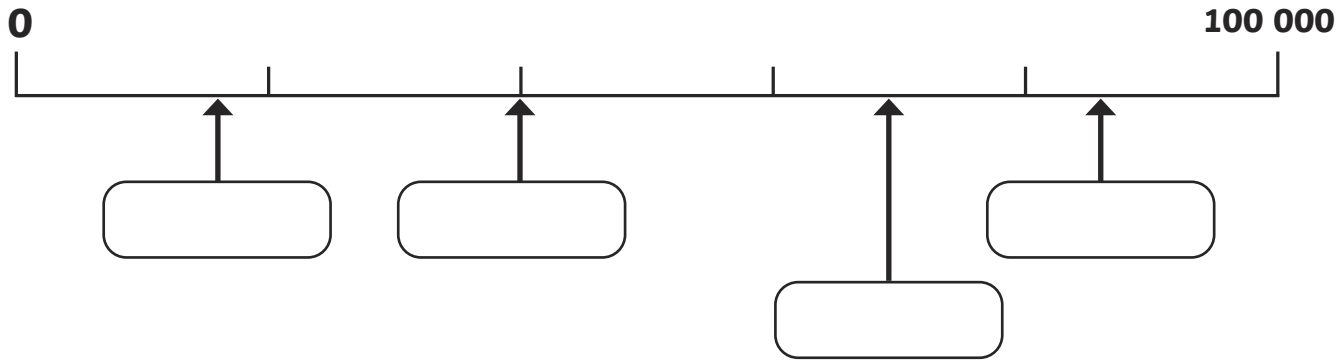

Estimate the value of the points marked on the number line below:

0 – 100 000 Number Line

Mark the following numbers on each number line below.

1.

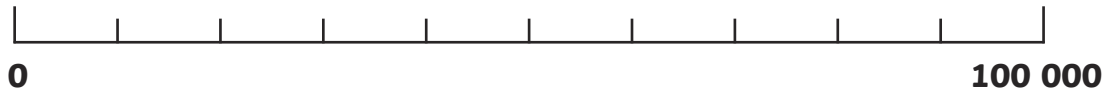

7500
   62 000
   89 000

2.

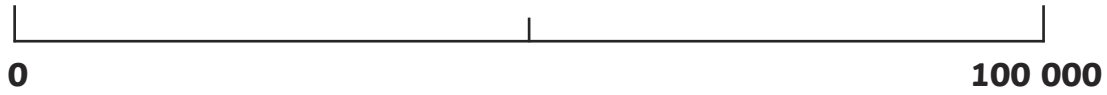

35 000
   96 500
   61 500

3.

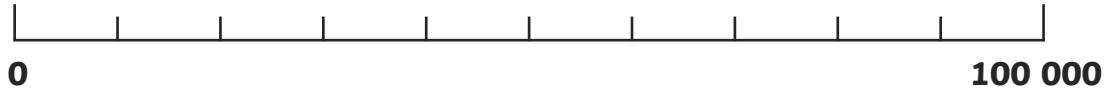

42 000
   6000
   58 000

4.

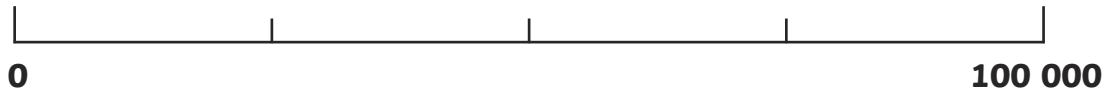

36 500
   77 500
   8000

5.

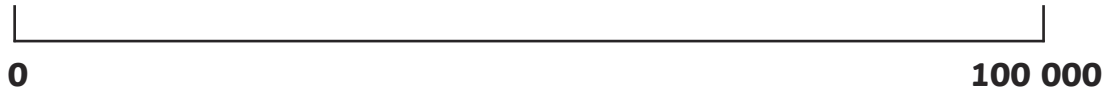

7500
   56 000
   89 000

6.

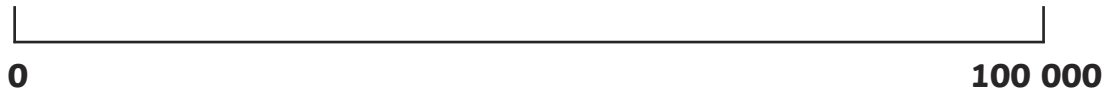

28 000
   82 000
   95 000

7. Estimate the value of the points marked on the number line below:

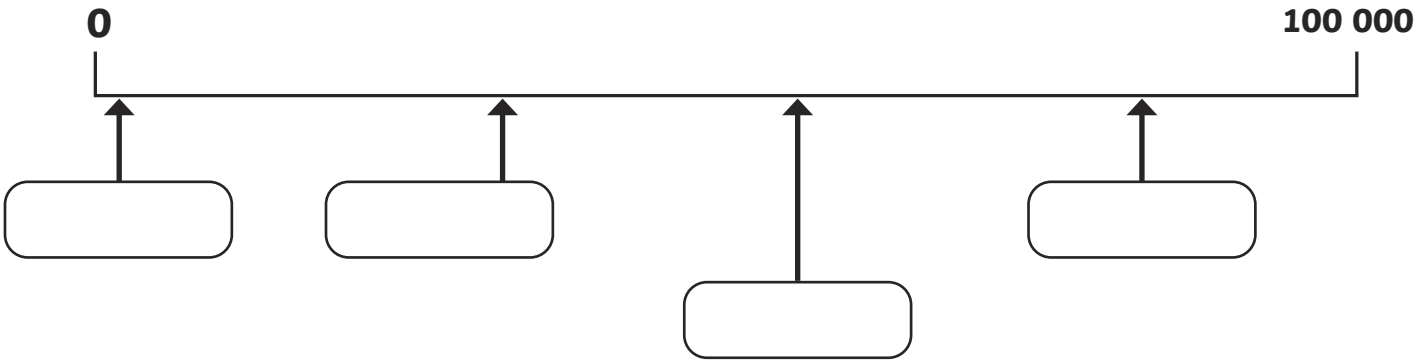