0 – 100 000 Number Line

Mark the following numbers on each number line below.

1.

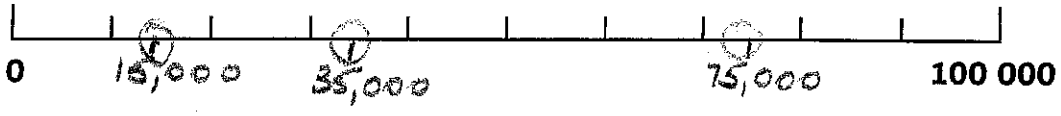

75 000
   35 000
   15 000

2.

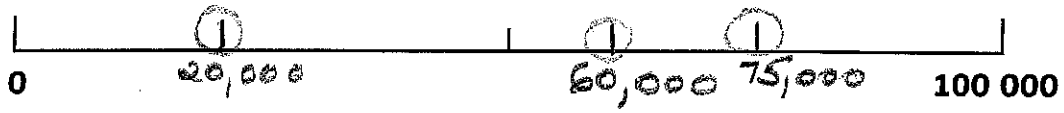

20 000
   60 000
   75 000

3.

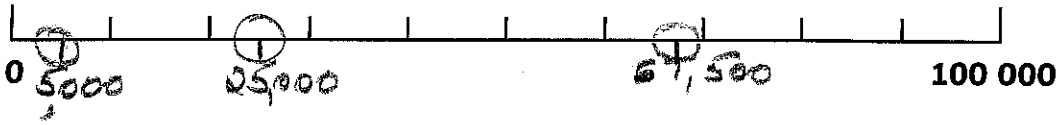

5000
   67 500
   25 000

4.

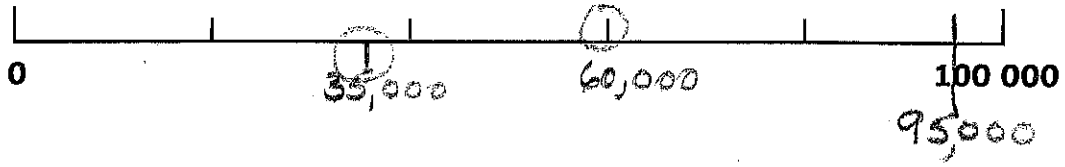

35 000
   95 000
   60 000

5.

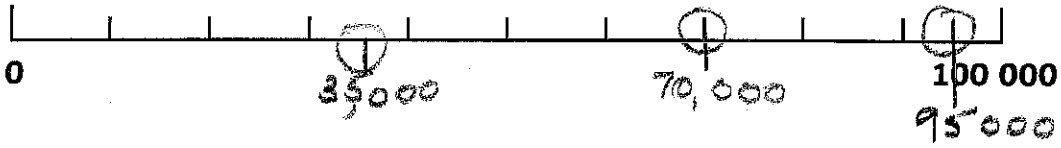

70 000
   35 000
   95 000

6.

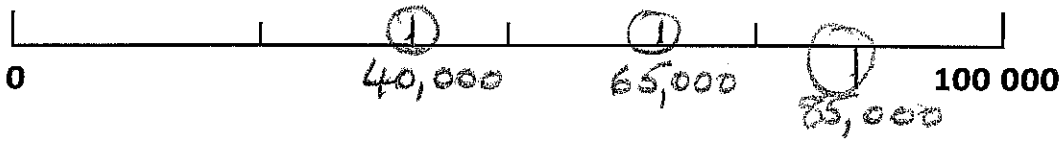

40 000
   85 000
   65 000

7.

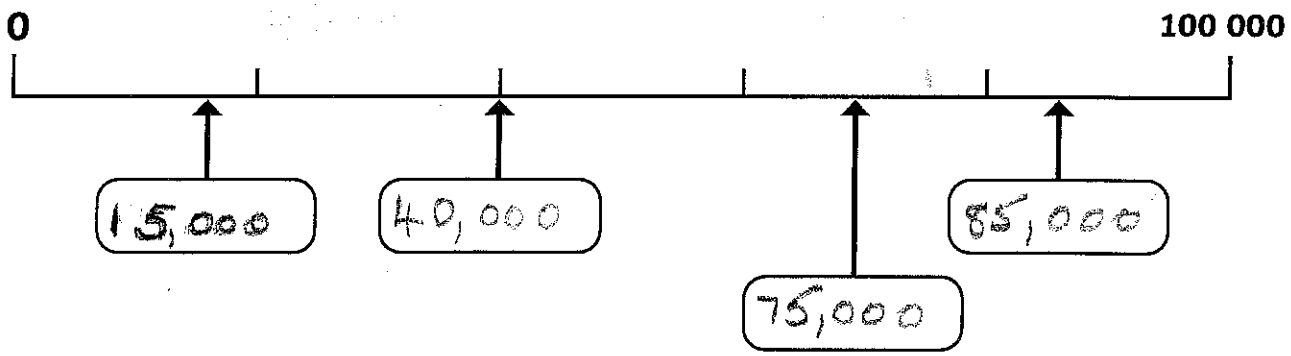

Estimate the value of the points marked on the number line below:

0 – 100 000 Number Line

Mark the following numbers on each number line below.

1.

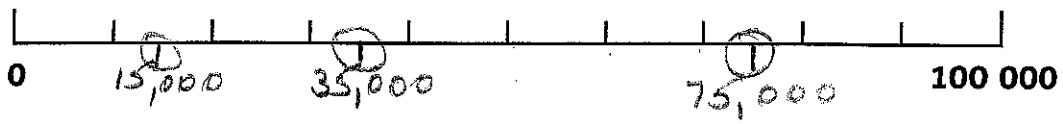

75 000
   35 000
   15 000

2.

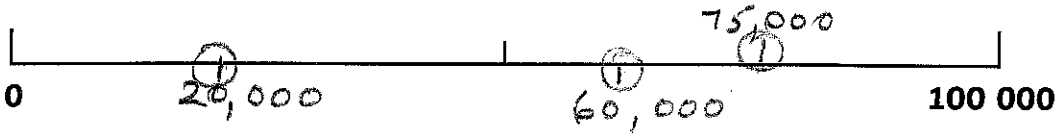

20 000
   60 000
   75 000

3.

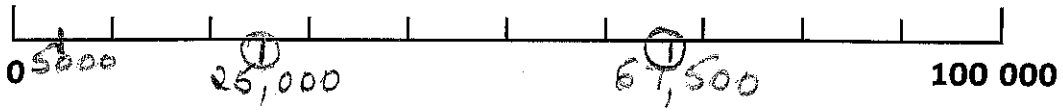

5000
   67 500
   25 000

4.

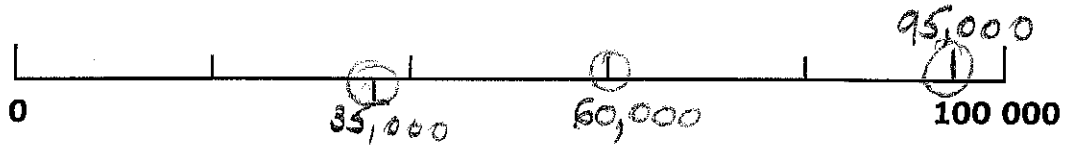

35 000
   95 000
   60 000

5.

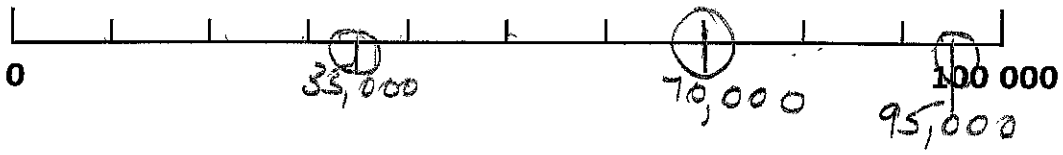

70 000
   35 000
   95 000

6.

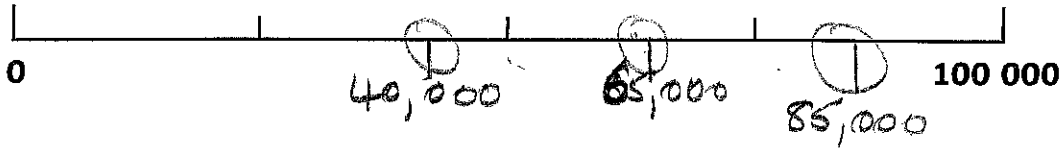

40 000
   85 000
   65 000

7.

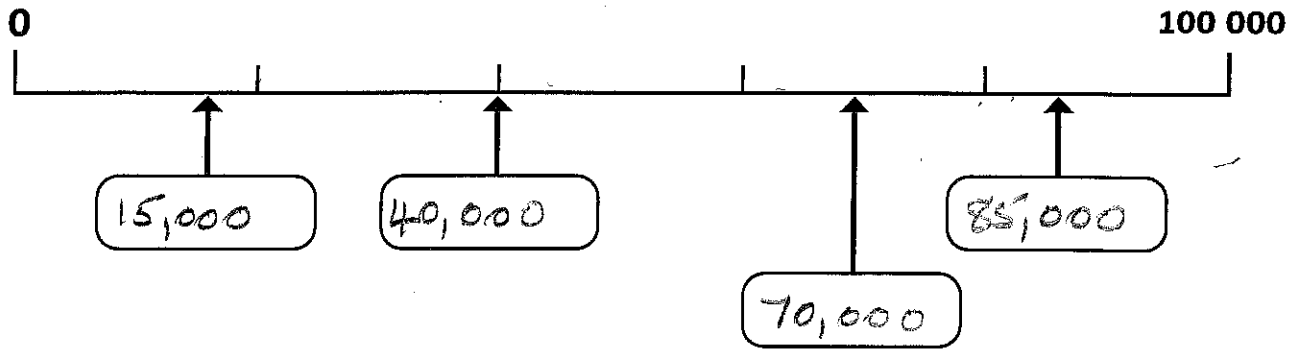

Estimate the value of the points marked on the number line below: